Les dominos des fractions

Atelier sur les fractions équivalentes

Trois filles et un enseignement autrement

DÉBUT

$\frac{1}{4}$

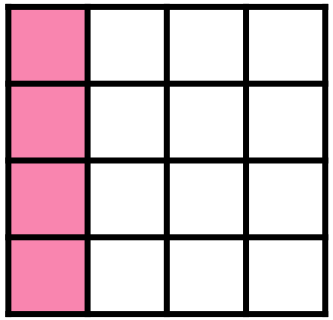

$\frac{2}{3}$

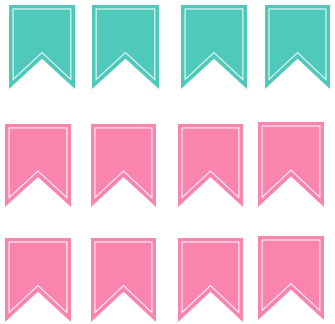

$\frac{3}{5}$

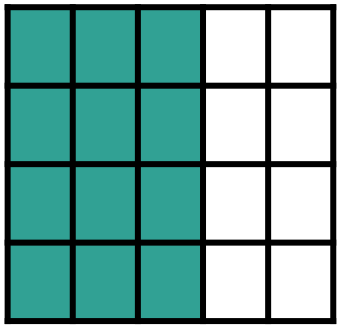

$\frac{3}{6}$

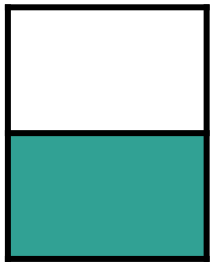

$\frac{1}{7}$

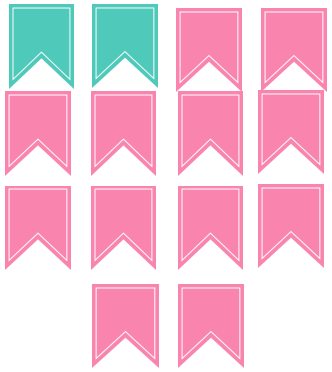

$\frac{16}{18}$

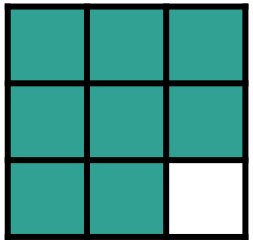

$$\frac{2}{11}$$

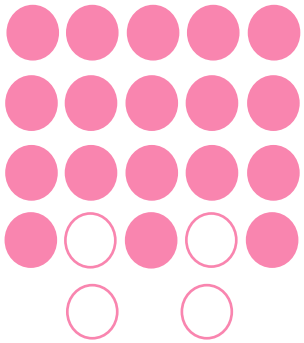

$$\frac{8}{10}$$

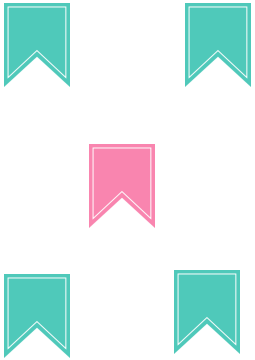

$$\frac{2}{12}$$

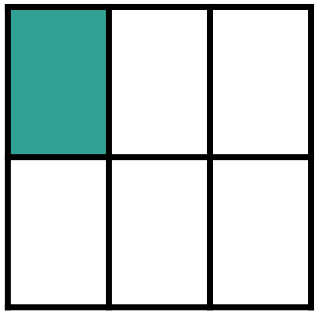

$$\frac{4}{13}$$

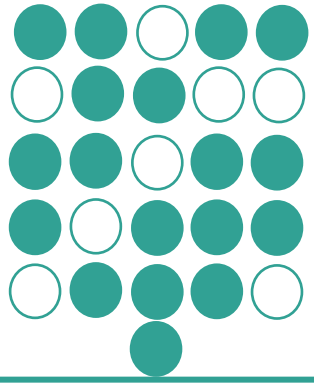

$$\frac{6}{7}$$

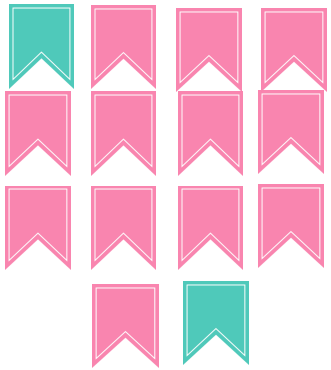

fin